Nome_____ Data_____

Intervalos Cromáticos IV

(Intervalos Maiores, Menores, Justos, Diminutos e Aumentados)

Escreva a nota acima da nota dada que completa o intervalo.

Exemplo

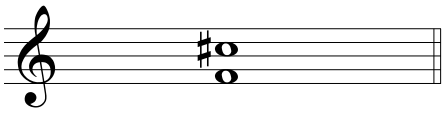

5°

1

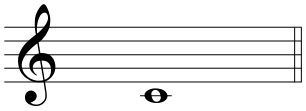

6M

2

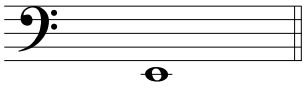

7M

3

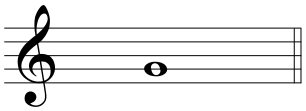

7m

4

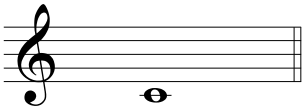

5°

5

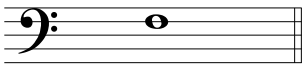

m3

6

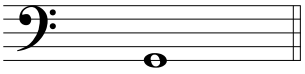

4°

7

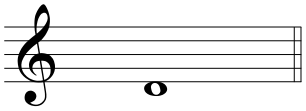

6M

8

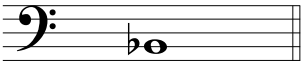

8J

9

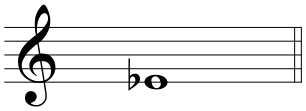

3M

10

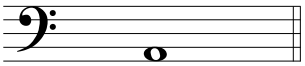

5°

11

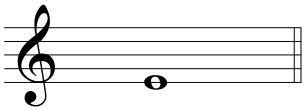

6m

12

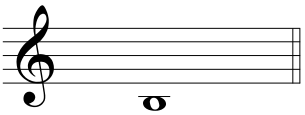

6M

13

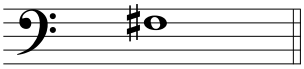

M2

14

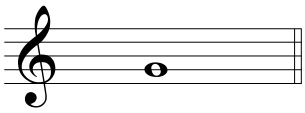

m2

15

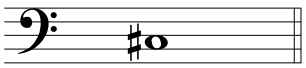

m3

16

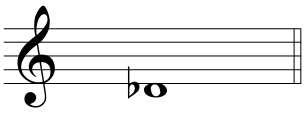

7m

17

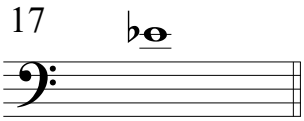

3M

18

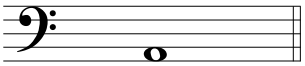

4+

19

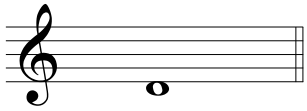

5J

20

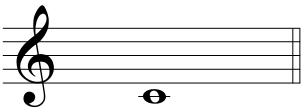

8+

21

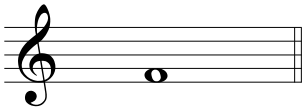

4J

22

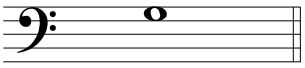

M2

23

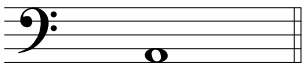

m3

24

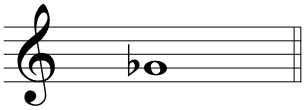

3M

Finale® Worksheets, Copyright © 2009 by MakeMusic, Inc.
MakeMusic grants permission to duplicate this worksheet for non-profit, educational use only, provided each copy includes this copyright notice.
Copies may not be sold or included in any materials offered for sale to the general public.