Nome_____ Data_____

Intervalos Maiores, Menores e Justos VI

Escreva a nota acima da nota dada que completa o intervalo.

Exemplo 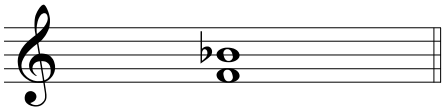

7m

---

1 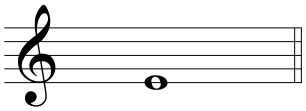

7m

2 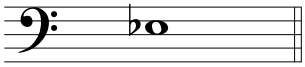

3m

3 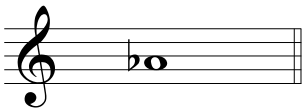

7M

4 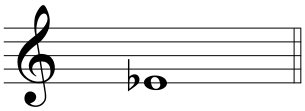

7m

5 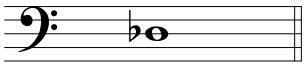

4J

6 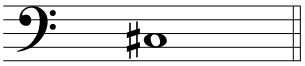

5J

7 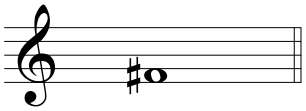

3M

8 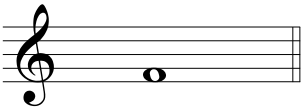

6M

9 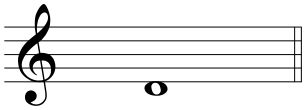

6m

10 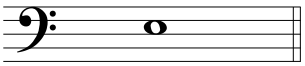

7M

11 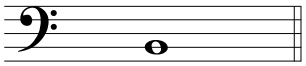

2M

12 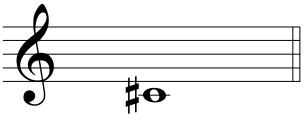

7m

13 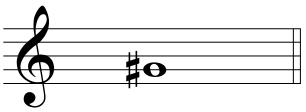

6m

14 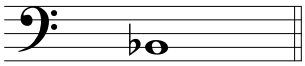

7M

15 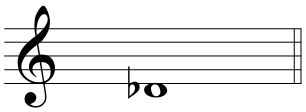

6m

16 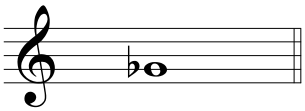

3M

17 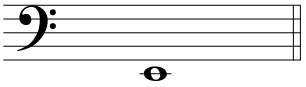

7m

18 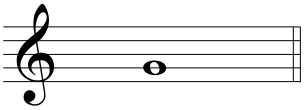

2m

19 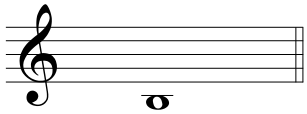

7m

20 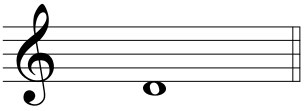

3m

21 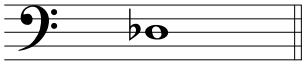

4J

22 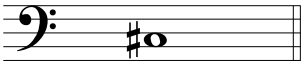

6m

23 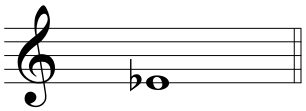

7M

24 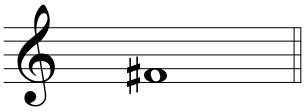

3M

Finale® Worksheets, Copyright © 2009 by MakeMusic, Inc.
MakeMusic grants permission to duplicate this worksheet for non-profit, educational use only, provided each copy includes this copyright notice.
Copies may not be sold or included in any materials offered for sale to the general public.