Nome_____ Data_____

Intervalos Maiores, Menores e Justos V

Escreva a nota acima da nota dada que completa o intervalo.

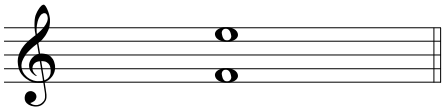

Exemplo

7M

1

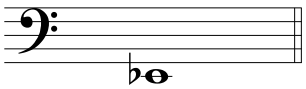

6M

2

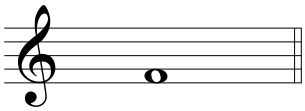

7m

3

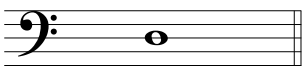

4J

4

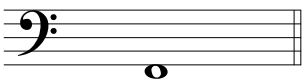

8J

5

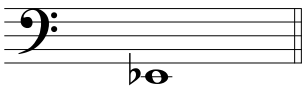

7M

6

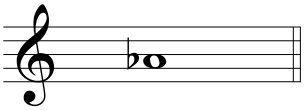

6m

7

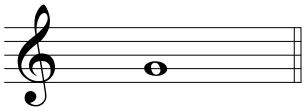

7m

8

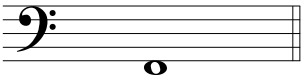

2m

9

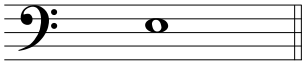

3M

10

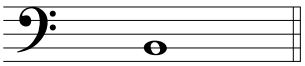

2M

11

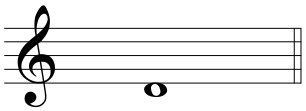

4J

12

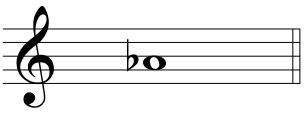

3m

13

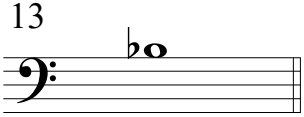

4J

14

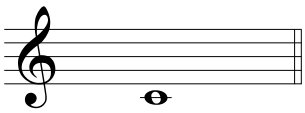

6m

15

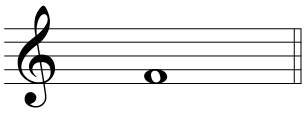

7M

16

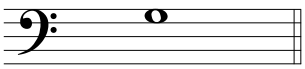

4J

17

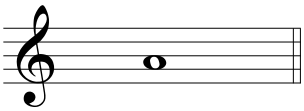

6M

18

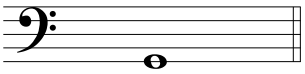

7M

19

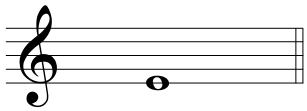

3M

20

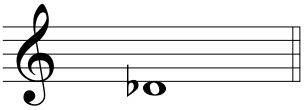

6m

21

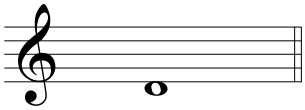

7M

22

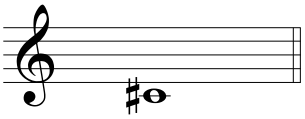

3M

23

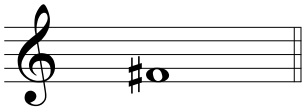

6m

24

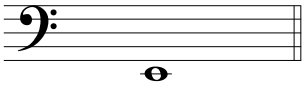

6M

Finale® Worksheets, Copyright © 2009 by MakeMusic, Inc.
MakeMusic grants permission to duplicate this worksheet for non-profit, educational use only, provided each copy includes this copyright notice.
Copies may not be sold or included in any materials offered for sale to the general public.