Nome_____ Data_____

Intervalos Maiores, Menores e Justos IV

Escreva a nota acima da nota dada que completa o intervalo.

Exemplo 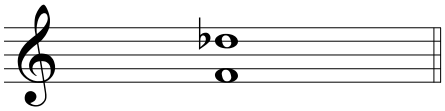

6m

---

1 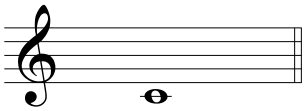

5J

2 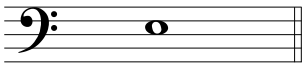

3m

3 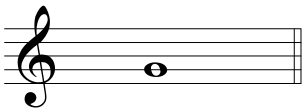

6M

4 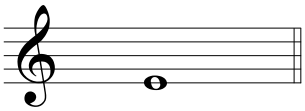

7m

5 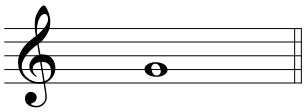

3M

6 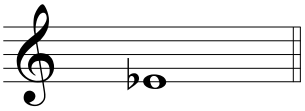

6M

7 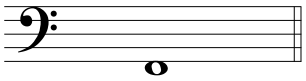

4J

8 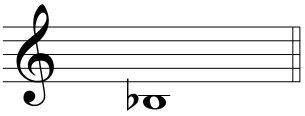

7M

9 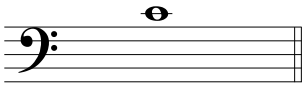

3m

10 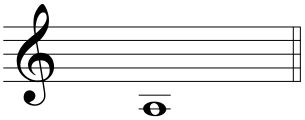

8J

11 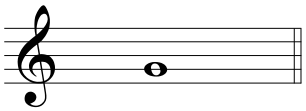

6m

12 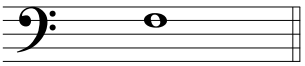

5J

13 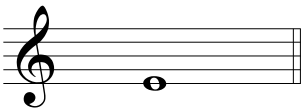

2M

14 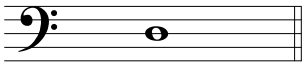

4J

15 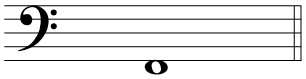

6M

16 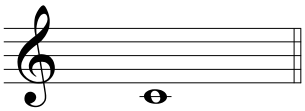

2m

17 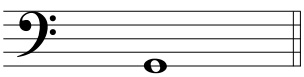

7M

18 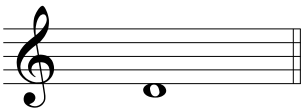

6m

19 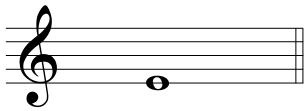

4J

20 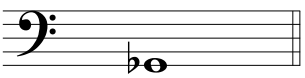

3M

21 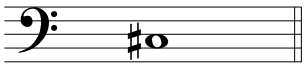

6M

22 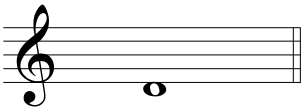

8J

23 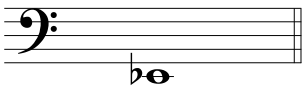

7m

24 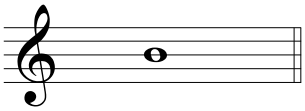

3M

Finale® Worksheets, Copyright © 2009 by MakeMusic, Inc.
MakeMusic grants permission to duplicate this worksheet for non-profit, educational use only, provided each copy includes this copyright notice.
Copies may not be sold or included in any materials offered for sale to the general public.