Nome_____ Data_____

Intervalos Maiores, Menores e Justos II

Nomeie os intervalos.

Use "M" para intervalos maiores,
"m" para intervalos menores e
"J" para intervalos justos.

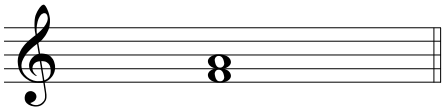

Exemplo

3M

---

1 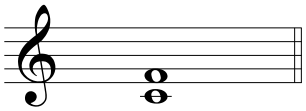
_____

2 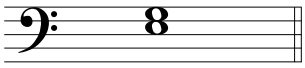
_____

3 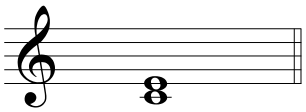
_____

4 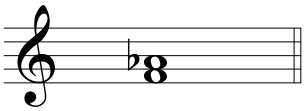
_____

5 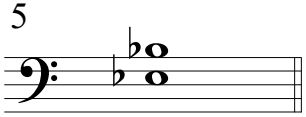
_____

6 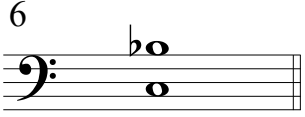
_____

7 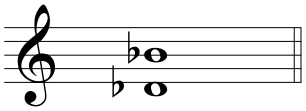
_____

8 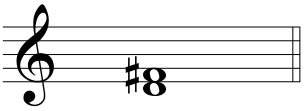
_____

9 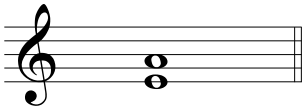
_____

10 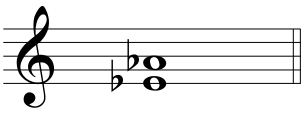
_____

11 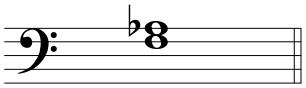
_____

12 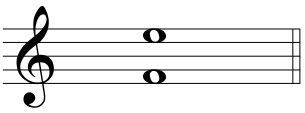
_____

13 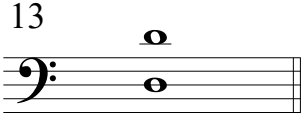
_____

14 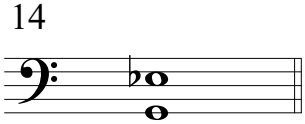
_____

15 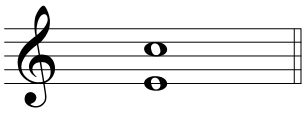
_____

16 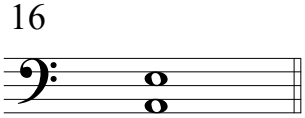
_____

17 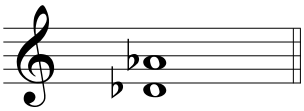
_____

18 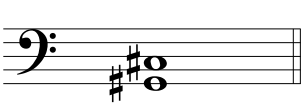
_____

19 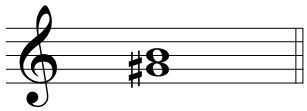
_____

20 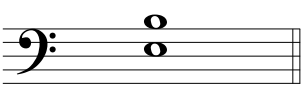
_____

21 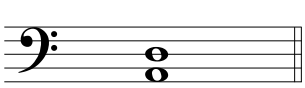
_____

22 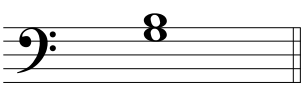
_____

23 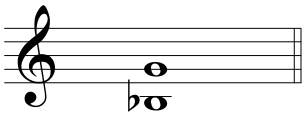
_____

24 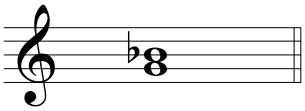
_____

Finale® Worksheets, Copyright © 2009 by MakeMusic, Inc.
MakeMusic grants permission to duplicate this worksheet for non-profit, educational use only, provided each copy includes this copyright notice.
Copies may not be sold or included in any materials offered for sale to the general public.