Nome_____ Data_____

# Intervalos Maiores, Menores e Justos I

Nomeie os intervalos.

Use "M" para intervalos maiores,
"m" para intervalos menores e
"J" para intervalos justos.

Exemplo 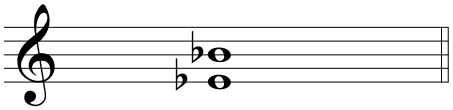

**5J**

---

1 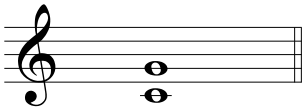 _____

2 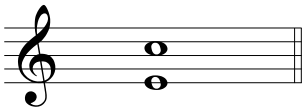 _____

3 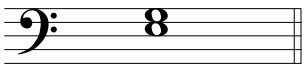 _____

4 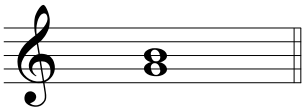 _____

5 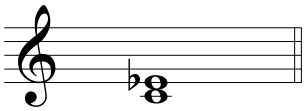 _____

6 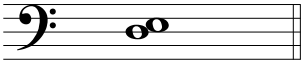 _____

7 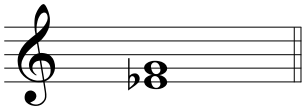 _____

8 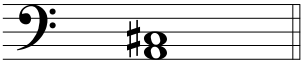 _____

9 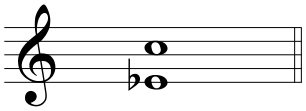 _____

10 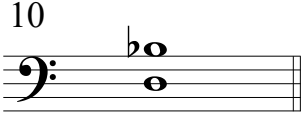 _____

11 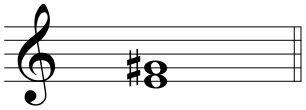 _____

12 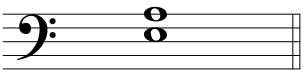 _____

13 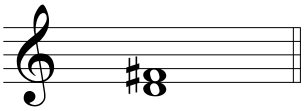 _____

14 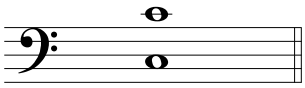 _____

15 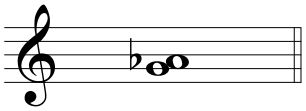 _____

16 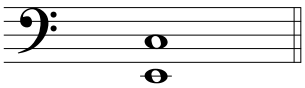 _____

17 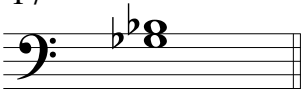 _____

18 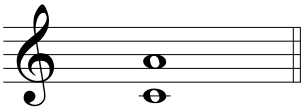 _____

19 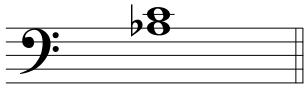 _____

20 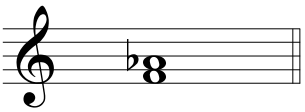 _____

21 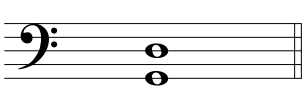 _____

22 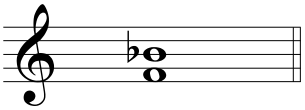 _____

23 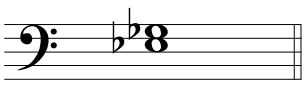 _____

24 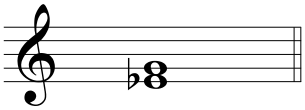 _____

*Finale® Worksheets*, Copyright © 2009 by MakeMusic, Inc.
MakeMusic grants permission to duplicate this worksheet for non-profit, educational use only, provided each copy includes this copyright notice.
Copies may not be sold or included in any materials offered for sale to the general public.